2021

ZOOLOGY-HONOURS-PRACTICAL

Paper: CC6-13-P

Full Marks: 30

The figures in the margin indicate full marks

Q1. Identify the following stages of chick embryo labelled as A and B. Write down 4 salient features of each.

[1+4] X 2=10

A

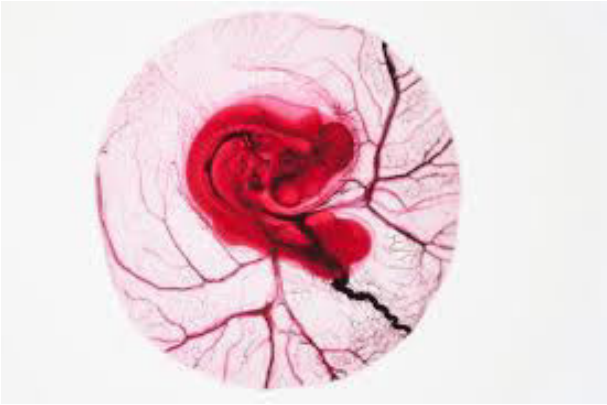

B

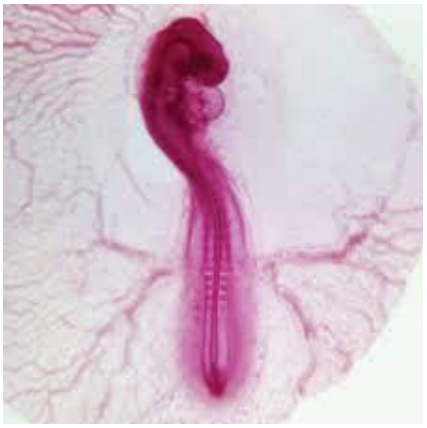

Q2. Identify the following stages of *Drosophila* life cycle labelled as A and B. Write 4 salient features of each.

[1+4] X 2=10

A

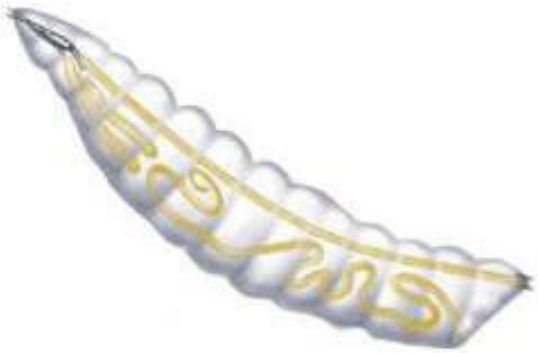

B

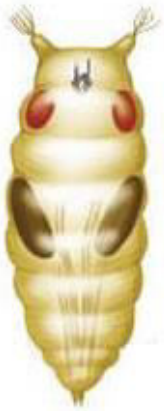

Q3. Identify the following larval stages labelled as A, B, C & D. Write 2 identifying characters of each.

[0.5+2] X 4=10

A

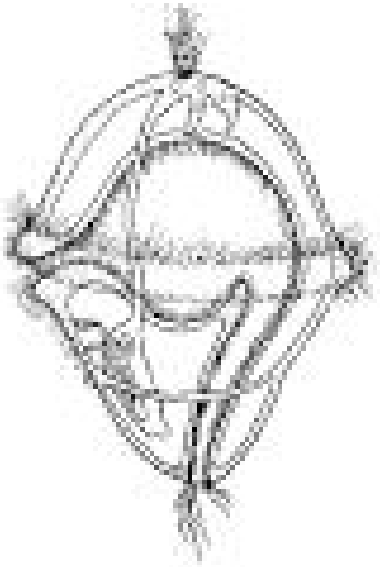

B

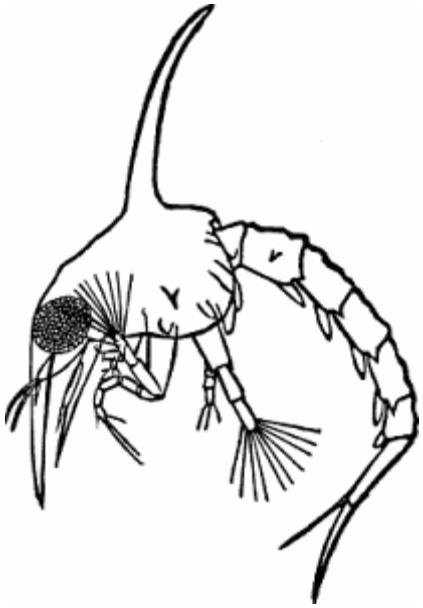

C

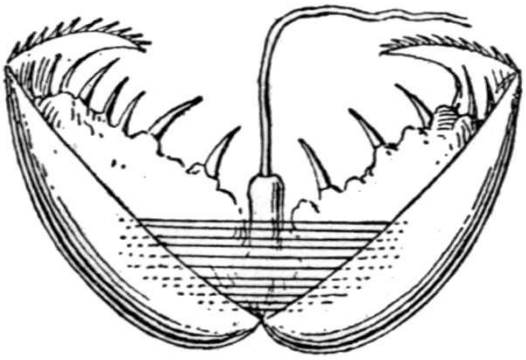

D

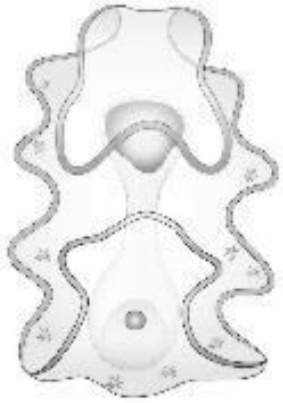